Proving triangles are similar using lengths

Q1

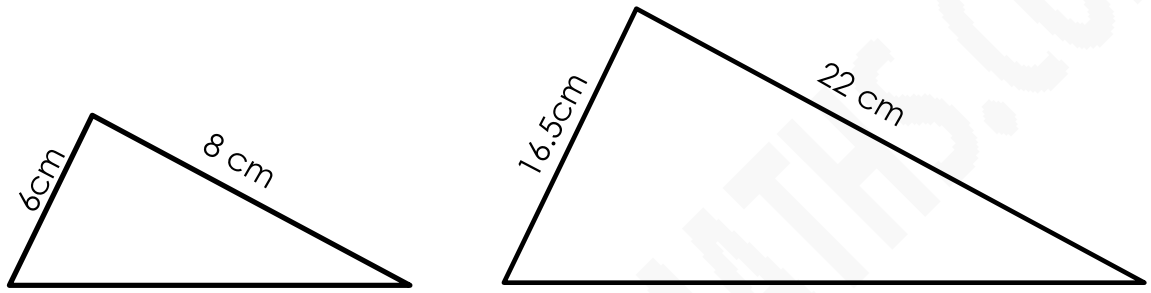

Prove that these two triangles are similar.

Q2

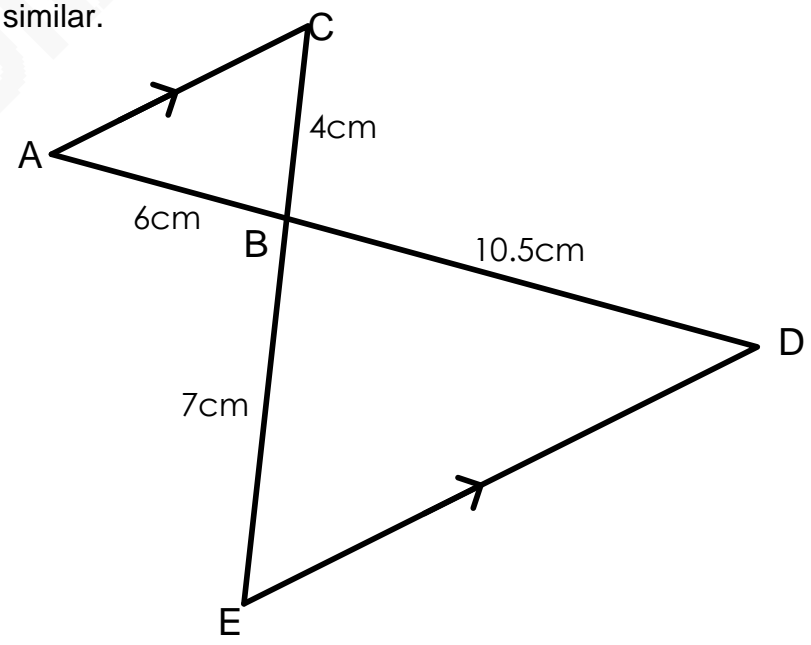

AB = 6cm, BC = 4cm, BD = 10.5 cm and BE = 7cm

Prove that triangles ABC and BDE are similar.

WWW.BIGBRAINMATHS.COM